Sequence Exercises: Motifs, Domains and Colocation

1. **Using InterPro domain searches to identify unannotated kinesin motor proteins.**
   Note: For this exercise use http://giardiadb.org

   a.

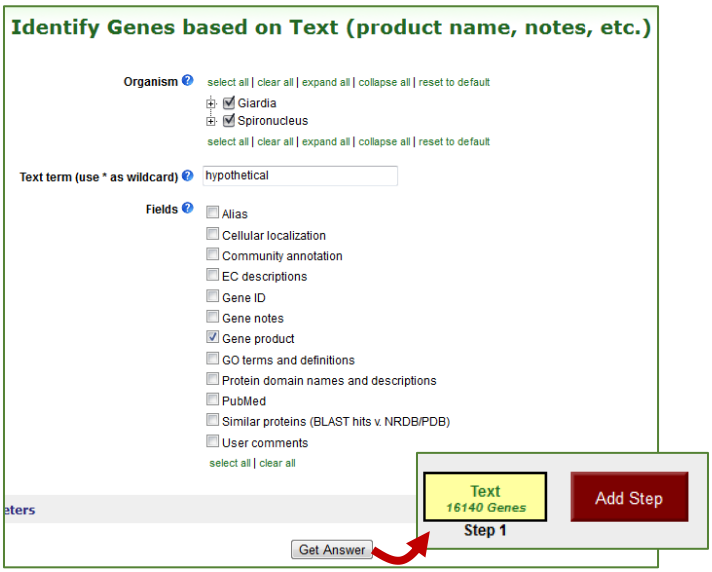

Identify all genes annotated as hypothetical in all *Giardia* assemblages. Use the full text search and look for genes with the word "hypothetical" in their product names.

   b.

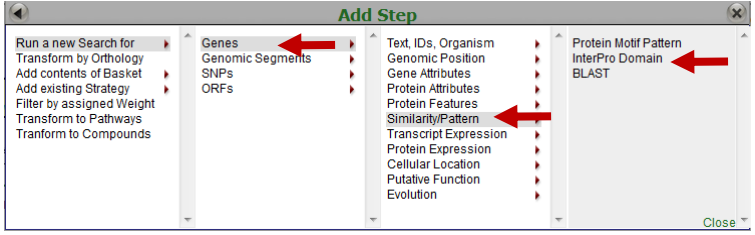

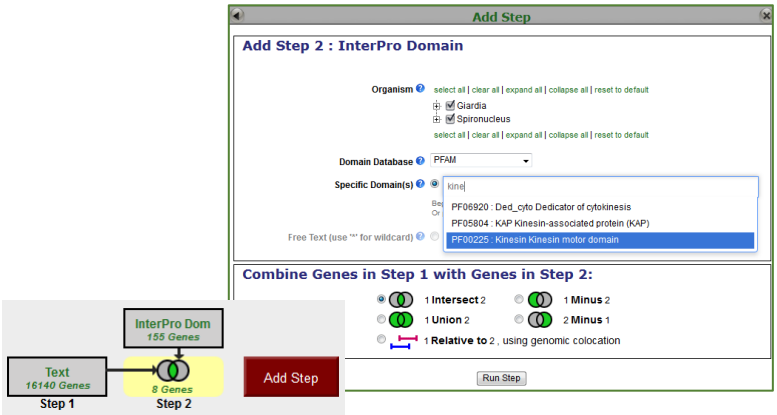

How many of these hypothetical genes have a kinesin-motor protein PFAM domain?

   - Add a step to the strategy. Go to the "Interpro Domain" search under similarity/pattern, start typing the work kinesin and it should autocomplete.

c.

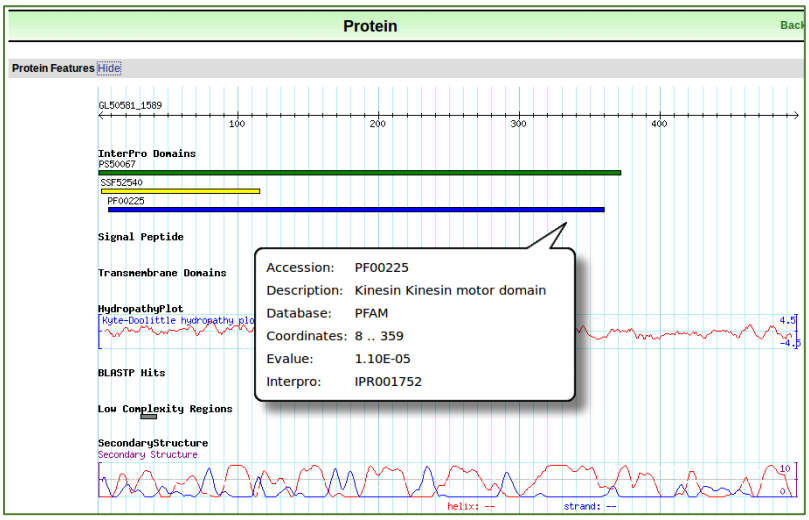

Go to the gene page for GL50581_1589 and look at the protein feature section. Does this look like a possible motor protein?

- Click on the ID for GL50581_1589 in the result table to go to the gene page. Scroll down to the protein section and mouse over the glyphs in the Protein Features graphic.

2. **Using regular expressions to find motifs in TriTrypDB: finding active trans-sialidases in *T. cruzi.***
   Note: for this exercise use http://tritrypdb.org

   a. *T. cruzi* has an expanded family of trans-sialidases. In fact, if you run a text search for any gene with the word "trans-sialidase", you return over 4000 genes among the strains in the database!!! Try this and see what you get.
   b.

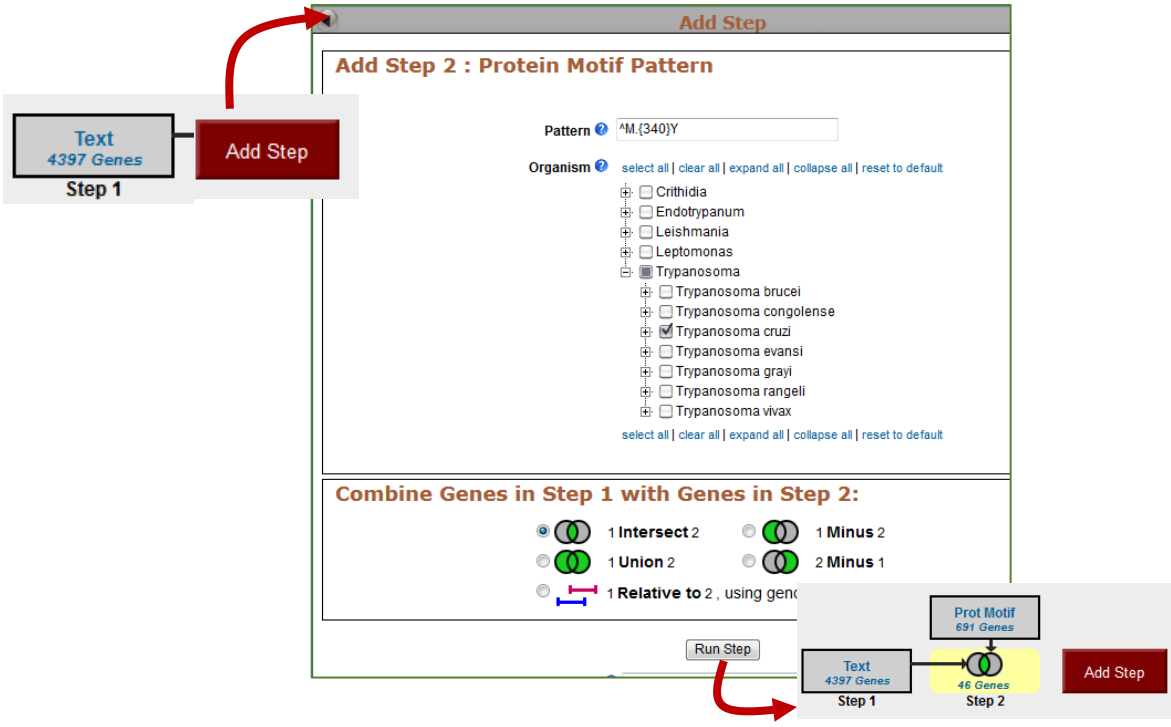

Not all of the genes returned in (a) are predicted to be active. It is known that active trans-sialidases have a signature tyrosine (Y) at position 342 in their amino acid sequence. Add a motif search step to the text search in 'a' to identify only the active trans-sialidases.

      - Write a regular expression that defines a protein sequence that starts with a methionine, and is followed by 340 of any amino acids, followed by a tyrosine 'Y'. Refer to regular expression tutorial if you need to.
      - http://tritrypdb.org/tritrypdb/im.do?s=0d7be75a64dbc2bb

3. Find Cryptosporidium genes with the YXXΦ receptor signal motif. Note: for this exercise use http://cryptodb.org

The YXXΦ (Y=tyrosine, X=any amino acid, Φ=bulky hydrophobic [phenylalanine, tyrosine, threonine]) motif is conserved in many eukaryotic membrane proteins that are recognized by adaptor proteins for sorting in the endosomal/lysosomal pathway. This motif is typically located in the c-terminal end of the protein.

a.

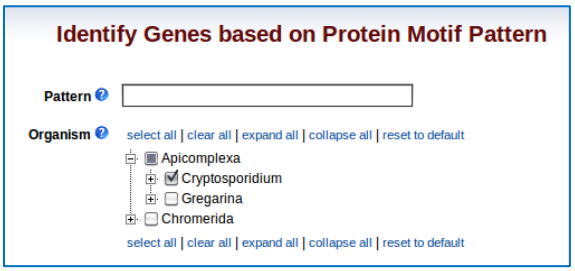

Use the "protein motif pattern" search to find all *Cryptosporidium* proteins that contain this motif anywhere in the terminal 10 amino acids of proteins. (hint: for your regular expression, remember that you want the first amino acid to be a tyrosine, followed any two amino acids, followed by any bulky hydrophobic amino acid (phenylalanine, tyrosine, threonine). Refer to regular expression tutorial if you need to).

b.

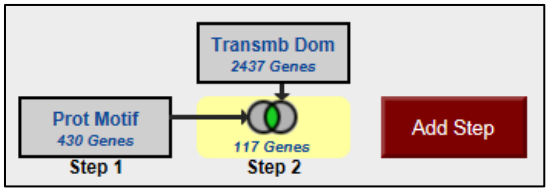

How many of these proteins also contain at least one transmembrane domain.

c.

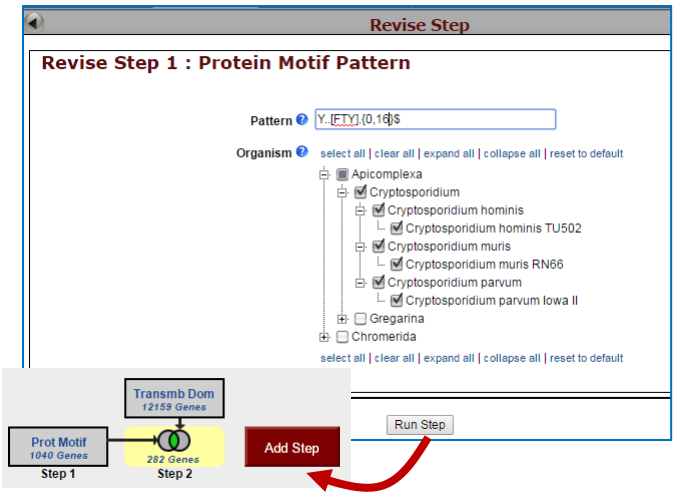

What would happen if you revise the first step (the motif pattern step) to include genes with the sorting motif in the C-terminal 20 amino acids? (hint: edit the first step and modify your regular expression) http://cryptodb.org/cryptodb/im.do?s=37e8b03ea8087b5a

4. Find fungal genes downstream of a regulatory DNA motif.
For this exercise use: http://fungidb.org

Transcriptional start sites are often located within a certain distance upstream of the genes or gene clusters that they regulate. In fungi, DNA motifs are also important for regulation of processes linked to host cell invasion or production of secondary metabolites. Readily available genomic data facilitate the discovery of regulatory motifs via examination of orthologous sequences.
The goal of this exercise is to identify all genes harboring upstream CACGTG motif, known for its role in transcriptional regulation. We will start our search in an extensively studied model organism *Saccharomyces cerevisiae*, and expand our search to *Fusarium graminearum*.

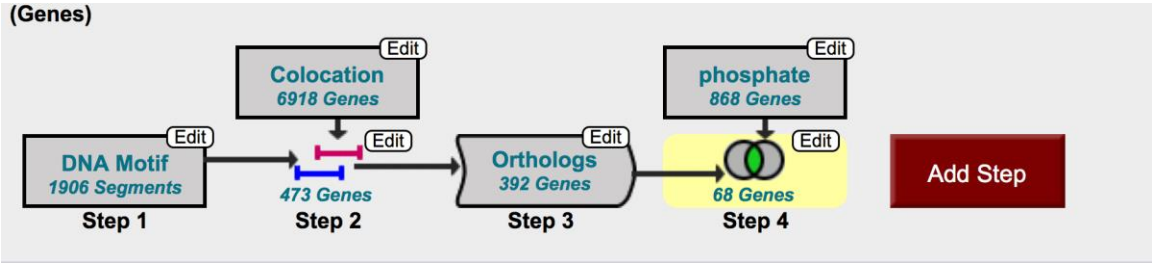

Here is a summary of the search strategy:

a.

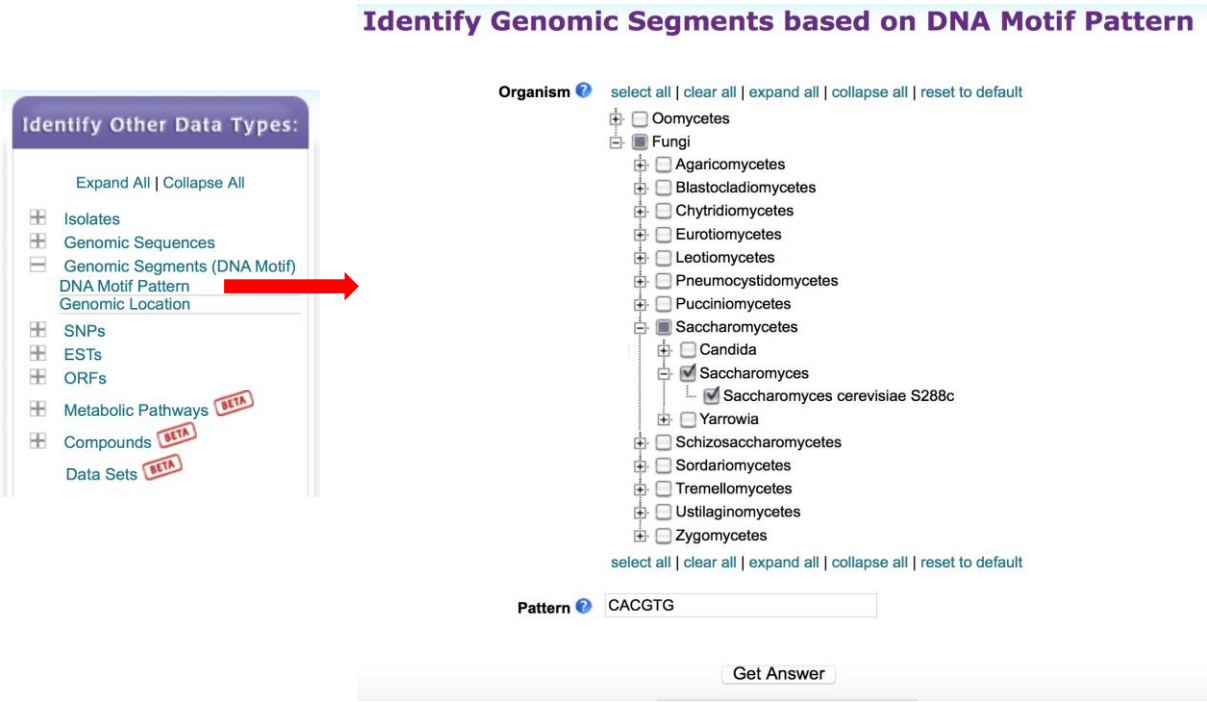

Find the CACGTG DNA motif in the *Saccharomyces cerevisiae* genome.

- Select the "Search for genomic segments (DNA motif)" menu from the Search menu and look for CACGTG in *S. cerevisiae*.

- Your search should return 1906 DNA segments containing GACGTG motif. Next, let's look for putative regulatory targets of this motif by searching for genes that are located 600bp downstream of this sequence.

b.

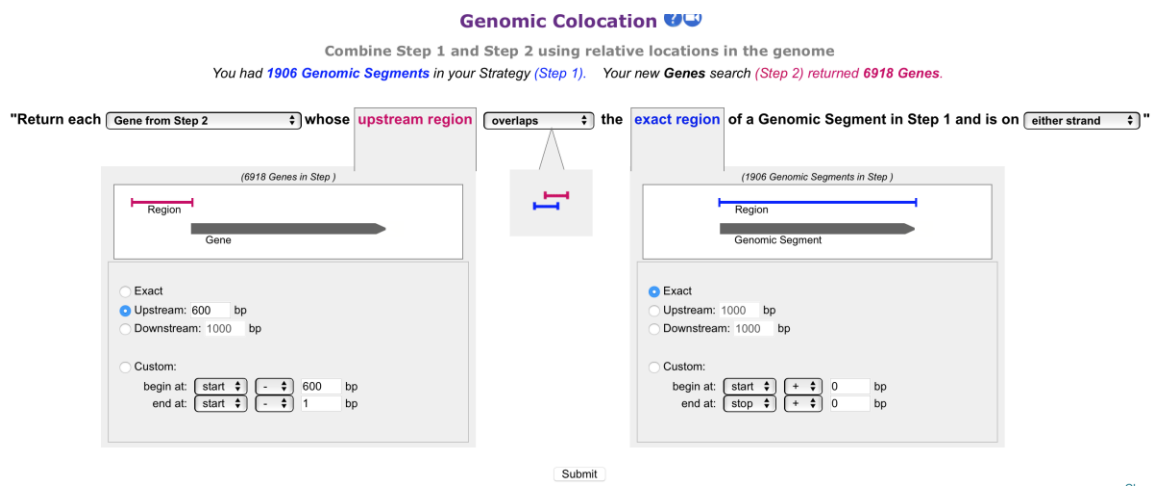

Identify genes with the CACGTG motif located 600bp upstream of an open reading frame.

EuPathDB offers a colocation function to identify genomic features within a specified distance of each other.

- Click "Add Step". Choose "Run a new search for Gene" > "Text" > "Organism" and select "Relative to genomic location".
- Set up the colocation using the following guidelines:

Return each gene from step 2 whose upstream region (600bp) overlaps the exact region of a Genomic Segment in Step1 (CACGTG) and is on either strand.

- Your search results should indicate that there are 473 genes that have *CACGTG* motif upstream of their reading frame.

c.

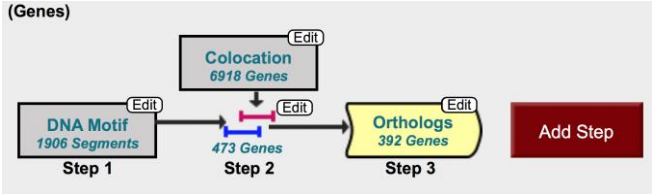

Identify orthologs *S. cerevisiae* genes in *Fusarium graminearum*.

All EuPathDB sites offer "Transform by Orthology" function, which is a comparative genomics approach to identify gene orthologs.

This function uses known classifications, OrthoMCL algorithm, and BLAST similarity search to order protein-coding genes from available sequenced genomes into groups of orthologs based on their similarity across multiple species.

Use "Add step" to initiate transformation by orthology. Your search in *F. graminearum* should return 392 hits.

Lipid biosynthesis plays an important role during the invasion of the plant cell by this fungal pathogen. Use the text search to look for genes associated with the lipid biosynthesis pathway in *F. graminearum*.

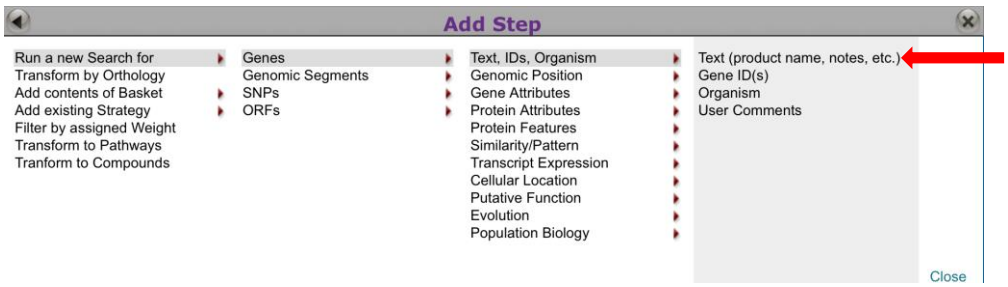

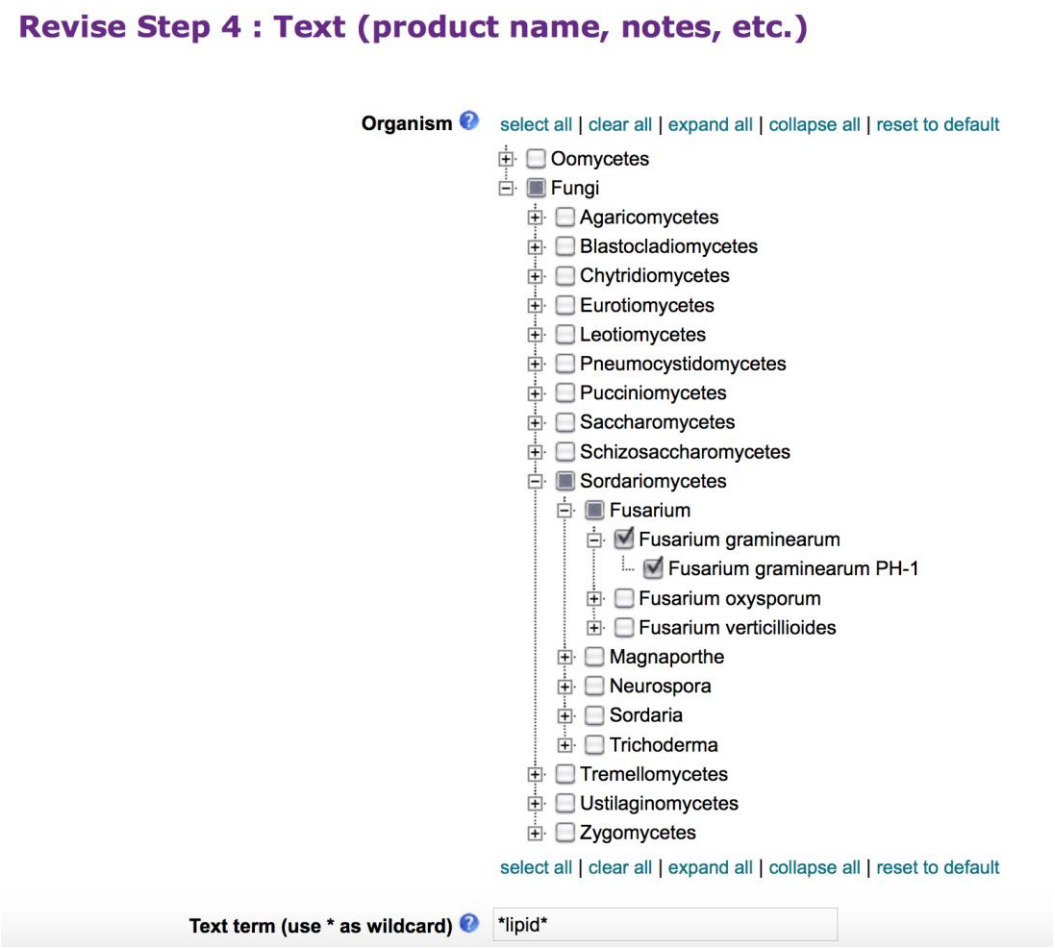

Examine returned results.

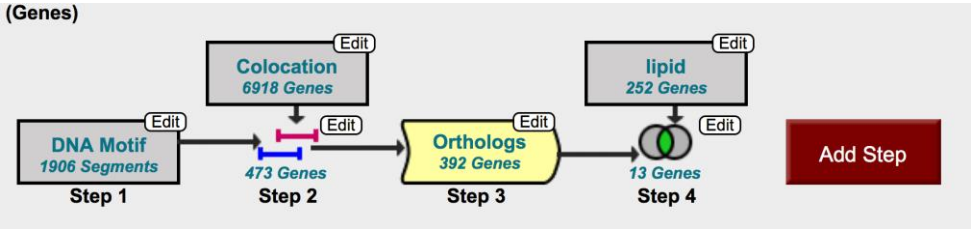

- Do all genes display word "lipid" in the gene product name?
- Click on the first gene listed: FGSG_15852. Look through the gene information page and determine the reason for which this gene is being displayed in your results.

d. Investigate GO enrichment and Metabolic pathways records via Analyze results tab.

Gene Ontology features three structured ontologies that describe gene products in terms of their (1) associated biological processes, (2) cellular components role, and (2) molecular functions in a *species-independent* manner**.**

Biological Process includes processes like the cell cycle, DNA replication, limb formation, etc. Cellular Component assigns gene function to location (for example, a gene product can function in an organelle and/or be a functional component of an enzyme complex). Molecular Function deals with the function/s carried out by a gene product.

It is not uncommon for the same gene product, especially if it belongs to multi-protein enzyme complex, to carry out multiple functions. In this case the same gene product may be identified in several molecular function that make up a biological process.

- Explore GO enrichment for cellular component via **Analyze Results** tab.
- How many GO terms were enriched in the Biological Process search?
- Sort results by the number of genes present in your search. Examine p-values for the results. Are these numbers consistent with your results?

Metabolic Enrichment function: Visualization of enzymatic and chemical flows within biosynthetic pathways.

How many metabolic processes were identified in your search?

Click on ec00564 - Glycerophospholipid metabolism

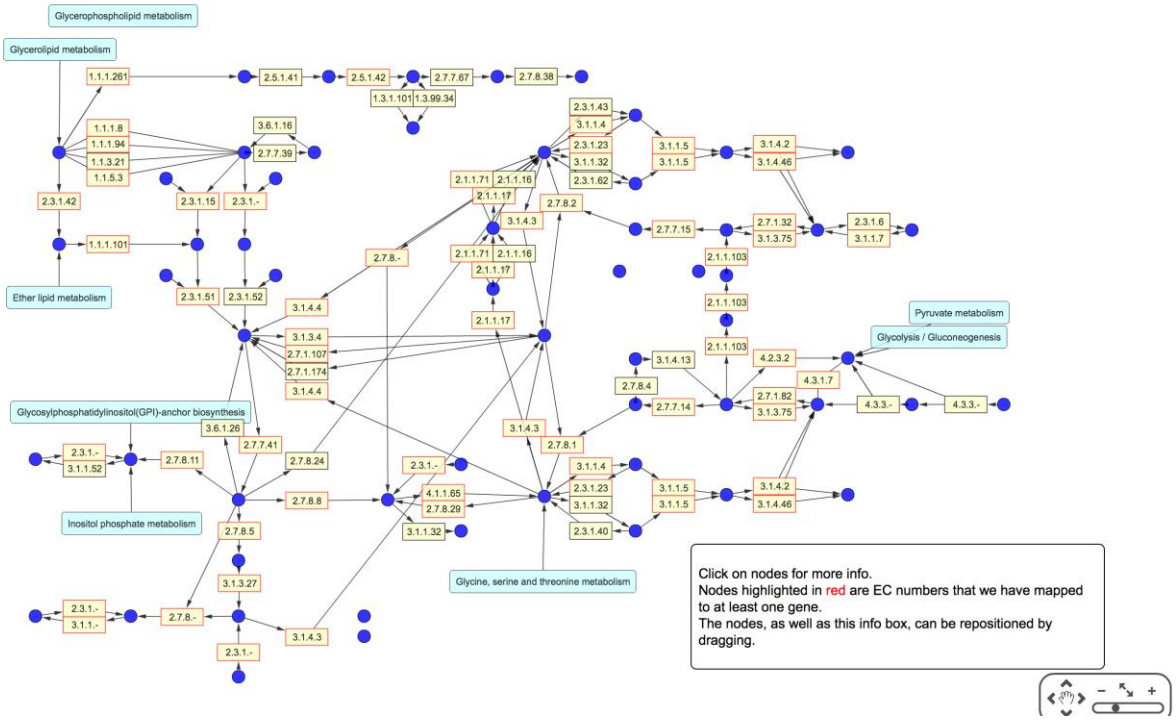

Find Pyruvate metabolism and identify Compound ID and a formula for Acetaldehyde.